Above & Below

Instructions: Is the item above or below the table?

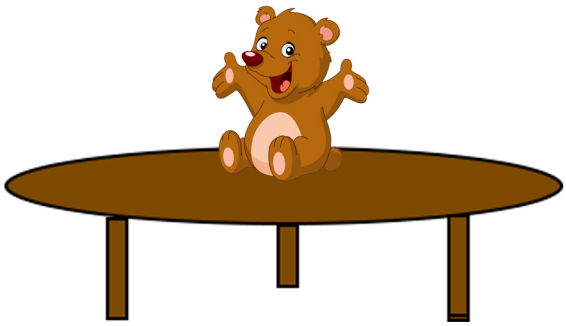

Above Below

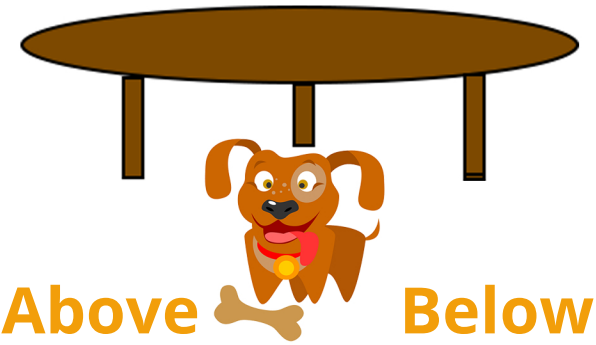

Above Below

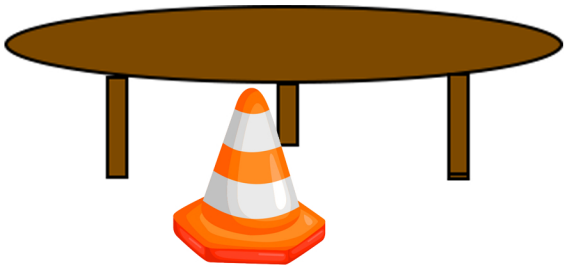

Above Below

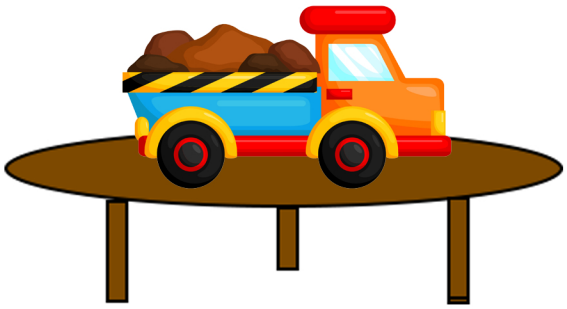

Above Below

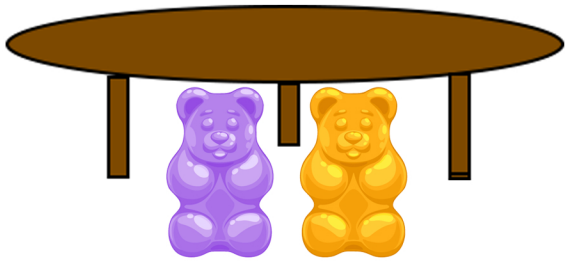

Above Below

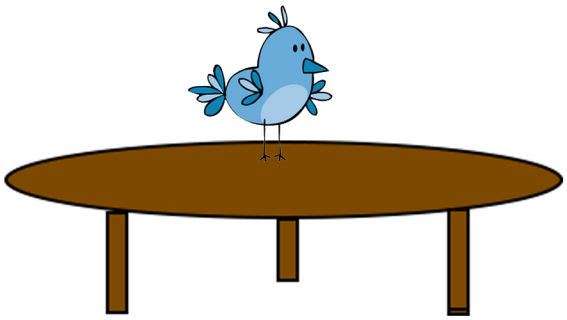

Above Below